Centro Educacional Líbano Brasileiro

Professora: Renata Lima

Turma: JIII – Educação Infantil

Disciplina: Matemática

1-

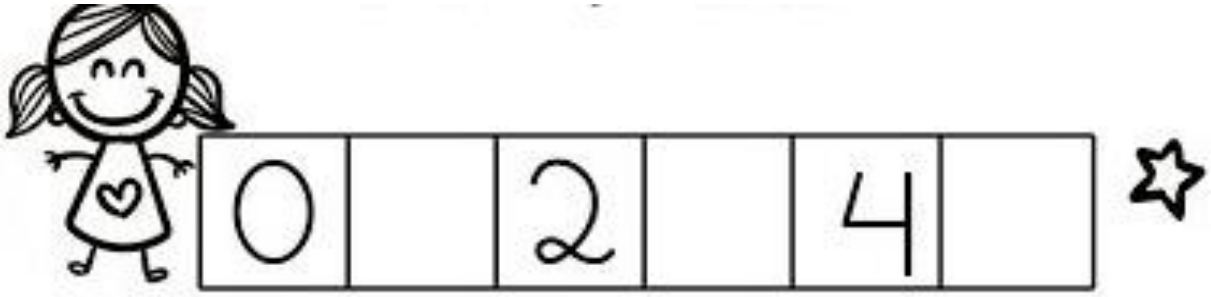

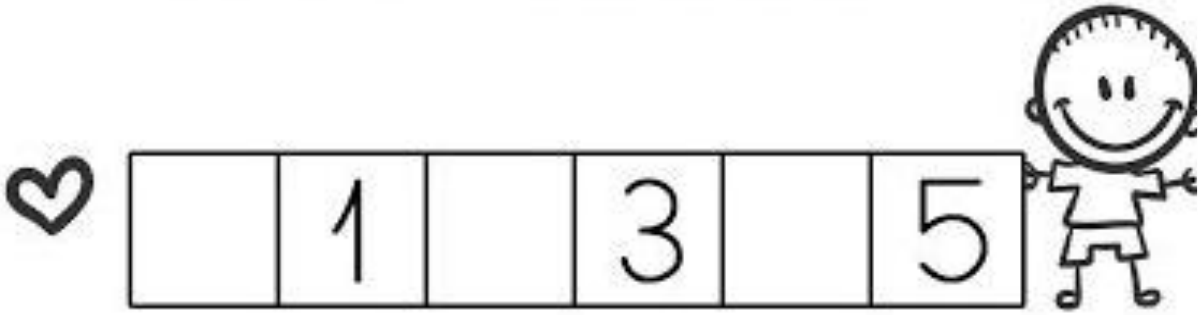

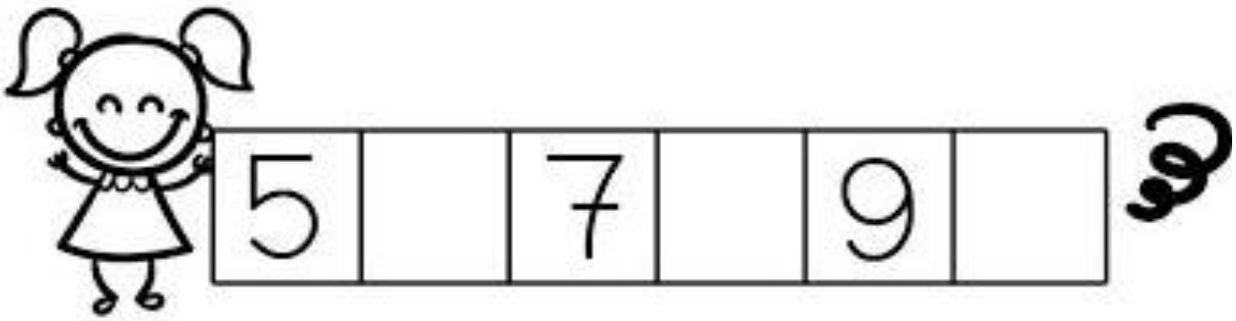

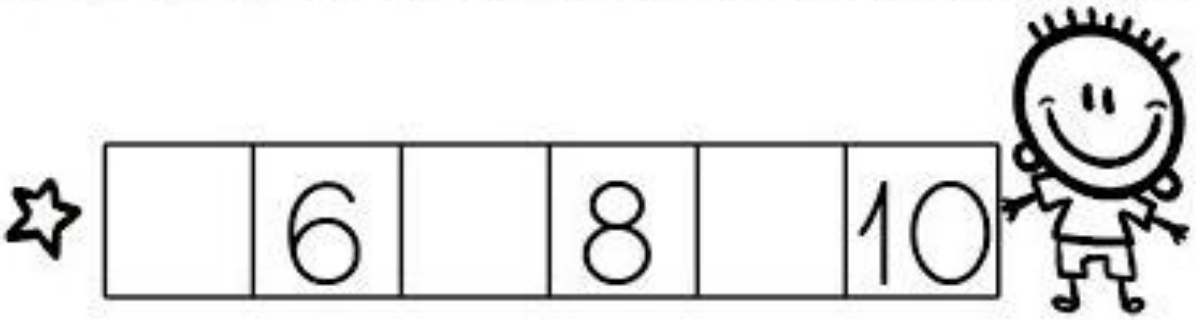

Complete a sequência.

2-

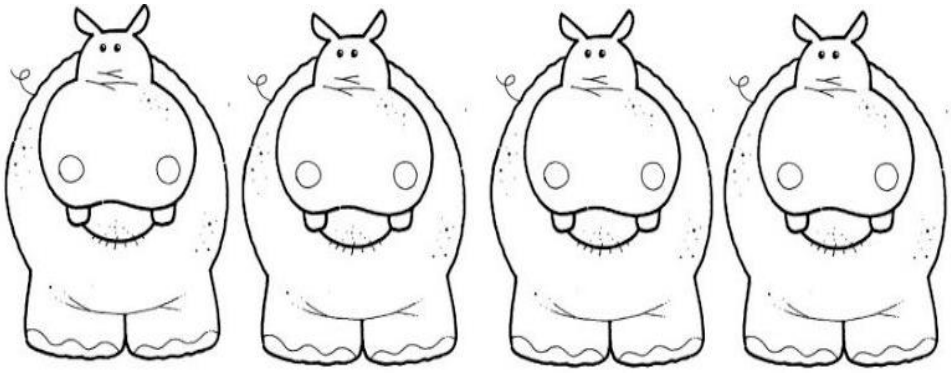

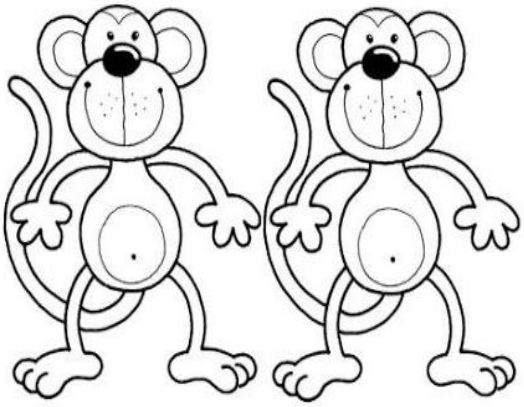

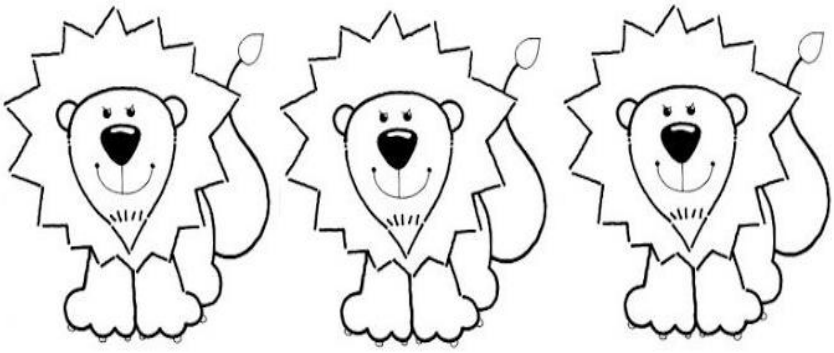

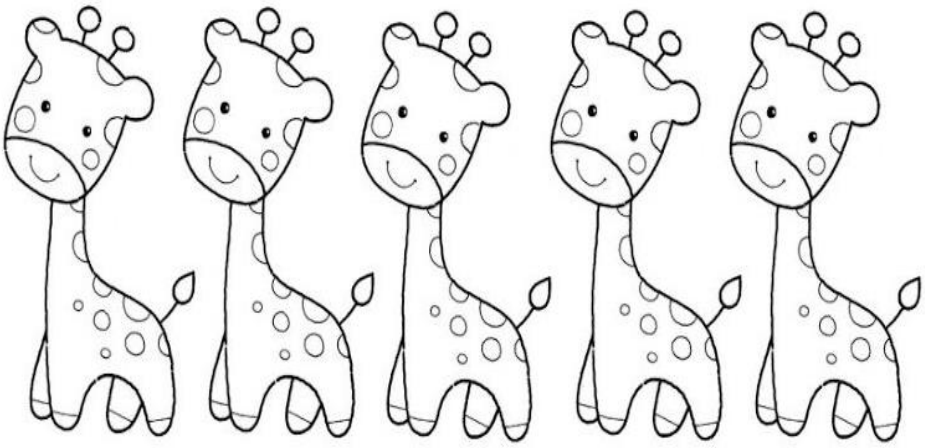

Contando e registrando.

3-

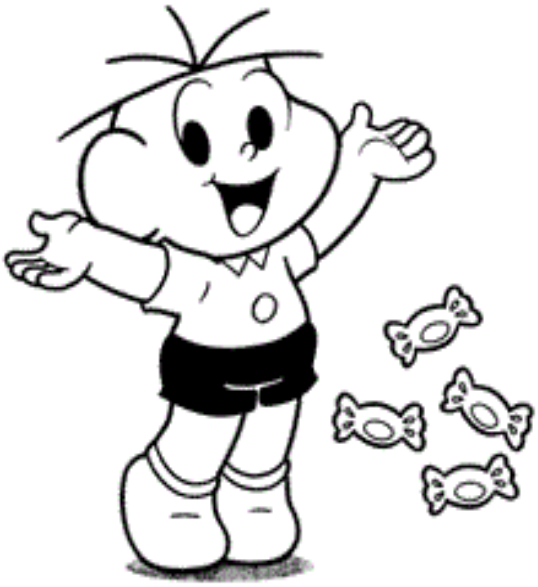

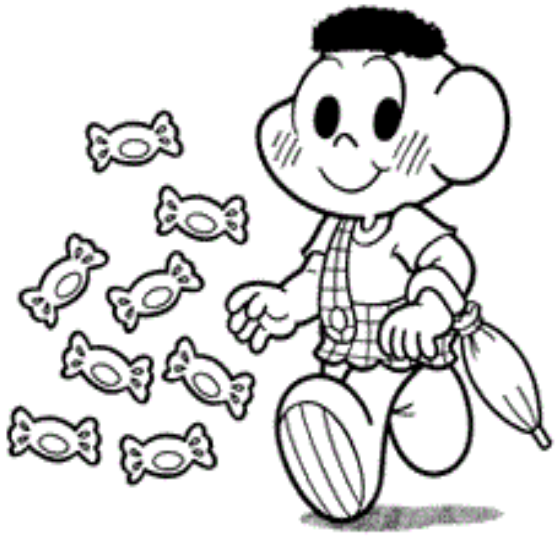

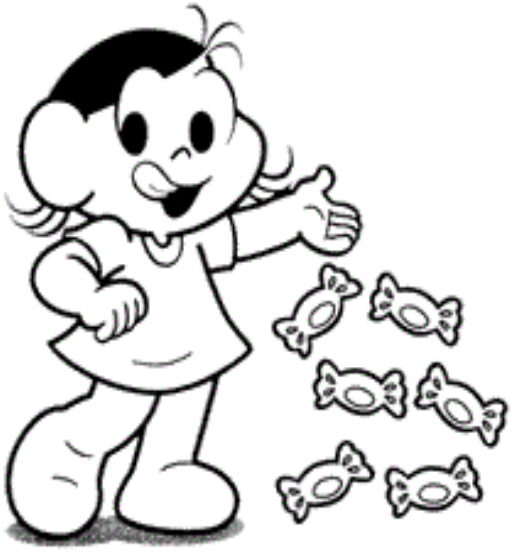

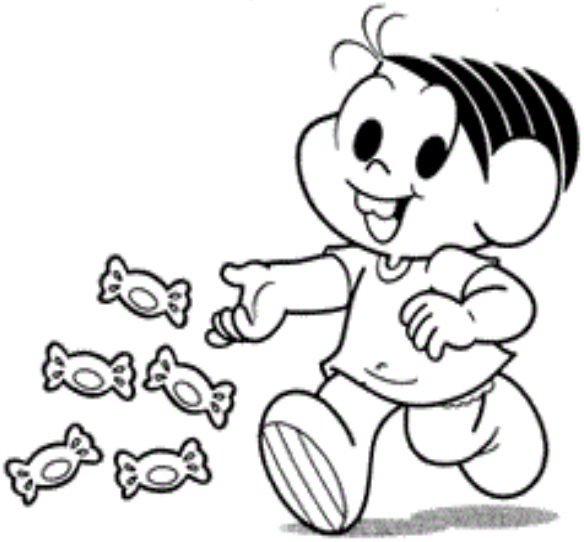

Que tal ajudar a turminha a descobrir quantas balas cada um possui? Em seguida vamos ligar cada personagem ao número de balas correspondente.

8	4	5	6

4- Vamos copiar!

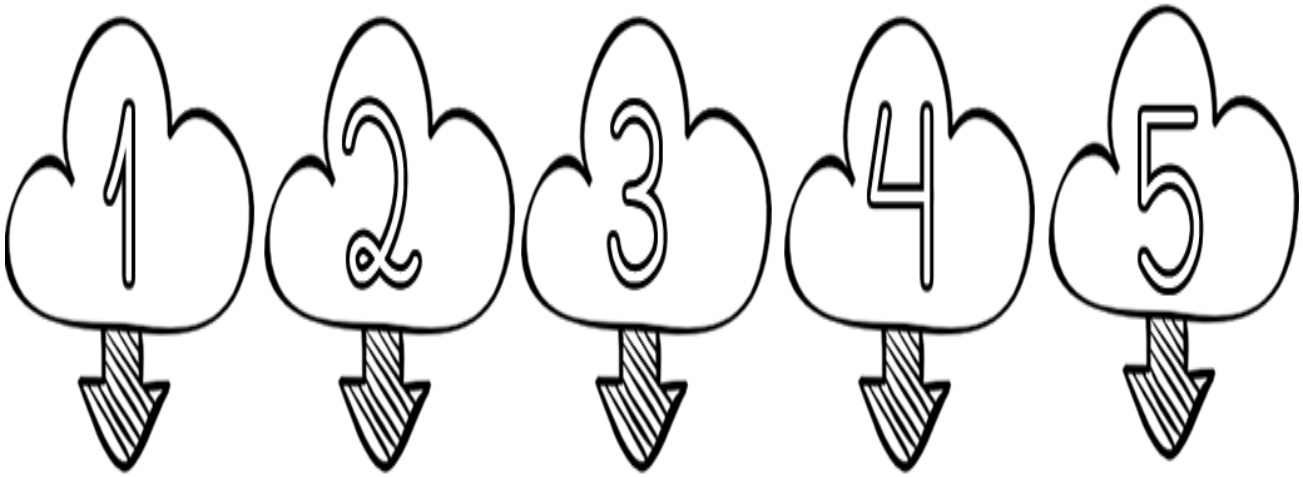

_____ _____ _____ _____ _____

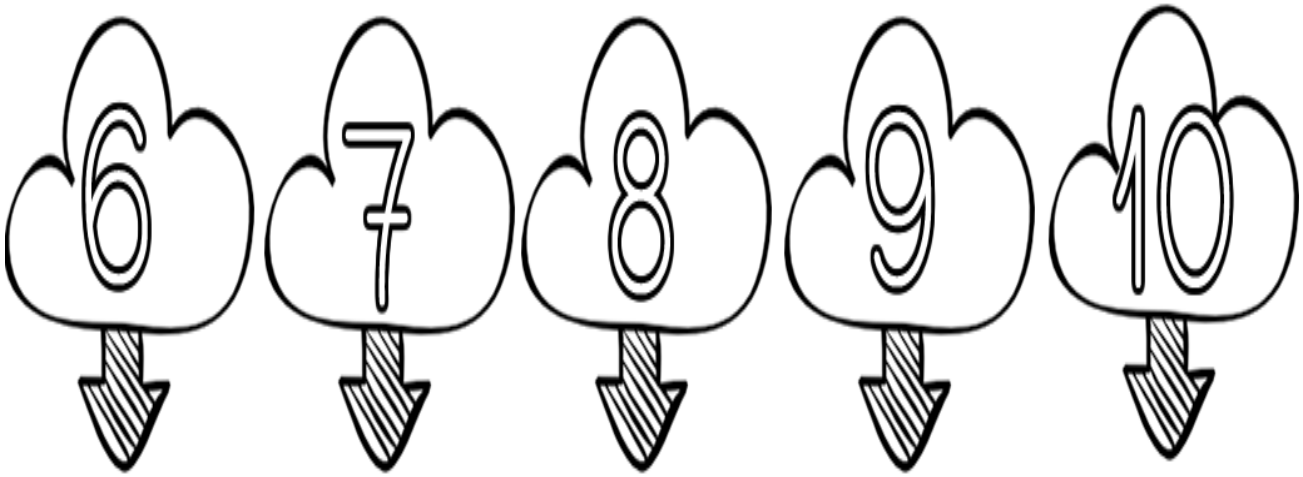

_____ _____ _____ _____ _____

Você é um sucesso!